## COUNTING OBJECTS BY TENS AND ONES

Count the objects and fill in the number bond and place value chart. Complete the number sentences by adding the tens and ones.

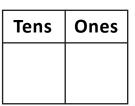




LU-	1 U



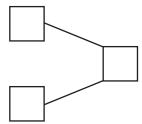








$$8 \times 1 = 8$$



2)













/	لــــــــــــــــــــــــــــــــــــــ

\_\_ + \_\_\_\_ = \_\_\_\_.

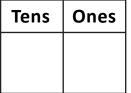
\_\_\_\_ tens + \_\_\_\_ ones = \_\_\_\_.

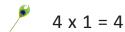


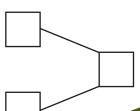












\_\_\_\_ tens + \_\_\_\_ ones = \_\_\_\_.